PHYSICS IN MOTION
gpb.org/physics-motion

Unit 5H
Parallel & Complex Circuits
Practice Problems

Name:

Date:

Work each of the following problems. SHOW ALL WORK.

1. Three 6 Ω resistors are wired in parallel together. What is the equivalent resistance of these three resistors?

2.

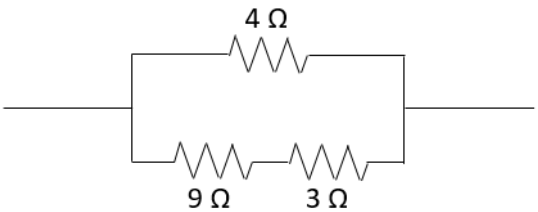

What is the equivalent resistance between the two terminals in the diagram below?

questions continued on next page

Copyright © 2018 Georgia Public Broadcasting. All rights reserved. Use or distribution by an unintended recipient is prohibited.

PHYSICS IN MOTION
gpb.org/physics-motion

Unit 5H
Parallel & Complex Circuits
Practice Problems

Name:

Date:

Work each of the following problems. SHOW ALL WORK.

3.

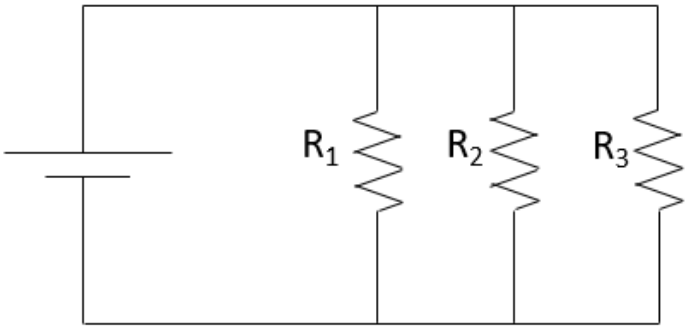

Complete the V I R chart for the circuit below:

	V (V)	I (A)	R (Ω)
Resistor 1			2
Resistor 2			3
Resistor 3			4
Total	9		

4.

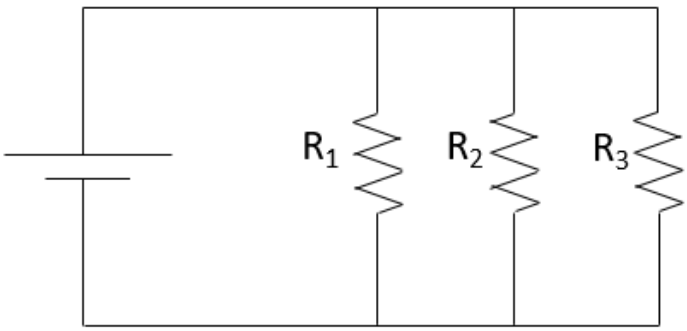

Complete the V I R chart for the circuit below:

	V (V)	I (A)	R (Ω)
Resistor 1			2
Resistor 2	6		
Resistor 3			3
Total		6	

questions continued on next page

Copyright © 2018 Georgia Public Broadcasting. All rights reserved. Use or distribution by an unintended recipient is prohibited.

PHYSICS IN MOTION
gpb.org/physics-motion

Unit 5H
Parallel & Complex Circuits
Practice Problems

Name:

Date:

Work each of the following problems. SHOW ALL WORK.

5.

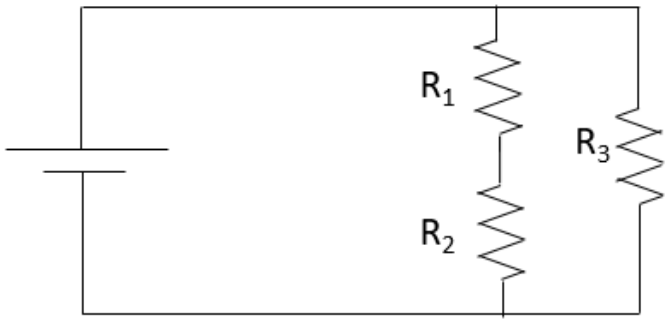

Complete the V I R chart for the circuit below:

	V (V)	I (A)	R (Ω)
Resistor 1			1
Resistor 2		3	2
Resistor 3			
Total		4	

6.

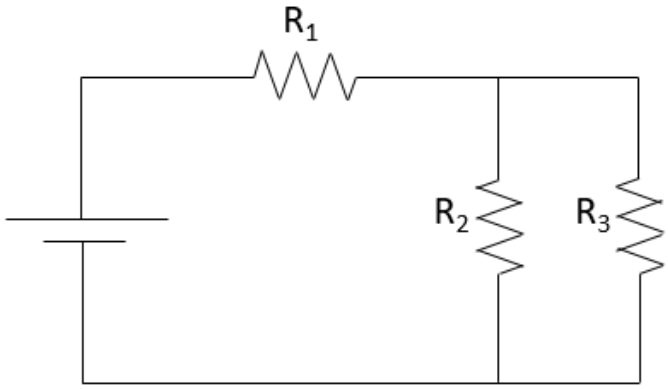

Complete the V I R chart for the circuit below:

	V (V)	I (A)	R (Ω)
Resistor 1			4
Resistor 2		0.5	
Resistor 3		1.5	
Total	12	2	

Copyright © 2018 Georgia Public Broadcasting. All rights reserved. Use or distribution by an unintended recipient is prohibited.