
(distant object)

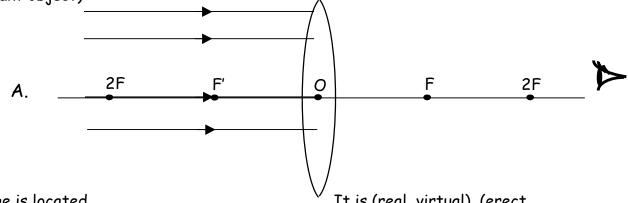


Image is located ______. It is (real, virtual), (erect, inverted), and enlarged, same size, reduced).

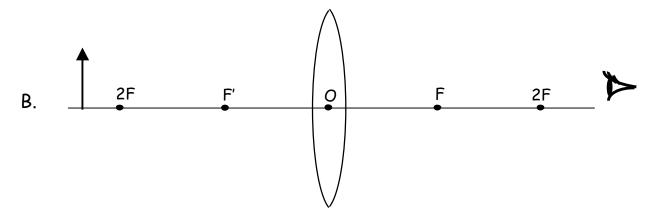


Image is located ______. It is (real, virtual), (erect, inverted), and enlarged, same size, reduced).

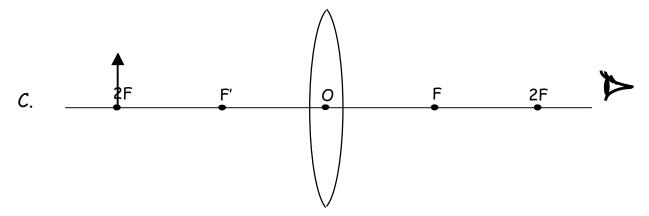


Image is located ______. It is (real, virtual), (erect, inverted), and enlarged, same size, reduced).

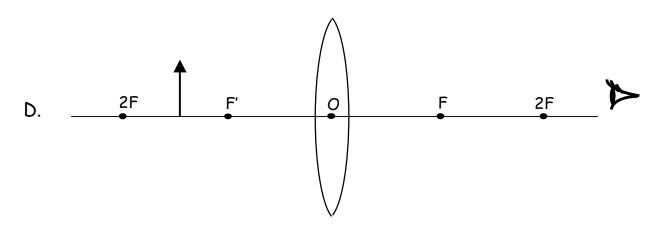


Image is located ______. It is (real, virtual), (erect, inverted), and enlarged, same size, reduced).

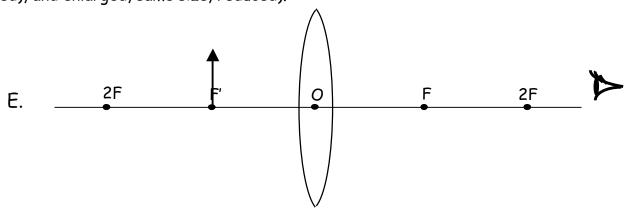


Image is located ______. It is (real, virtual), (erect, inverted), and enlarged, same size, reduced).

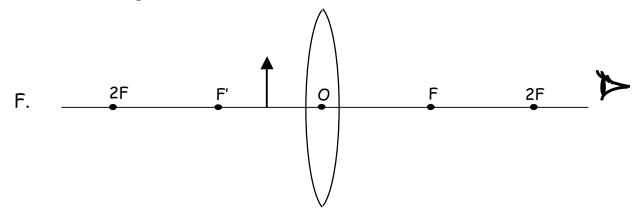


Image is located ______. It is (real, virtual), (erect, inverted), and enlarged, same size, reduced).